Uhrzeit

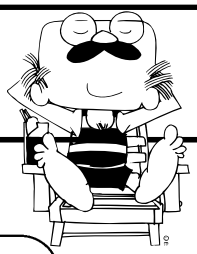

Wie spät ist es?

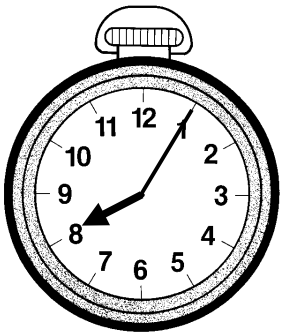

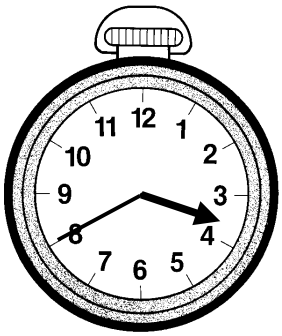

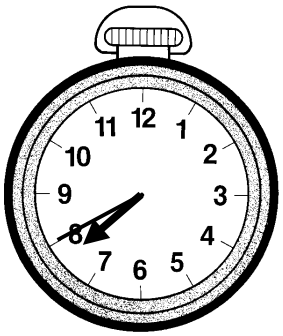

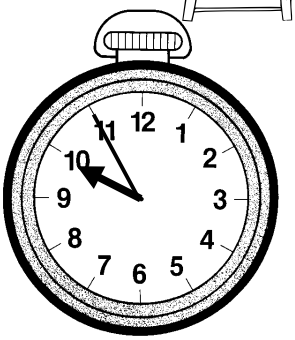

____ Uhr ____ min _____ _____ _____

____ Uhr ____ min _____ _____ _____

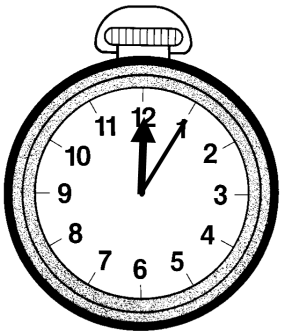

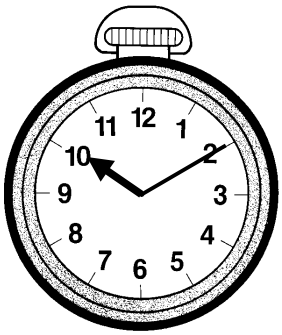

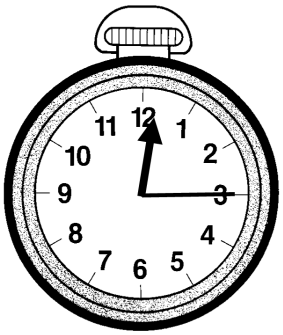

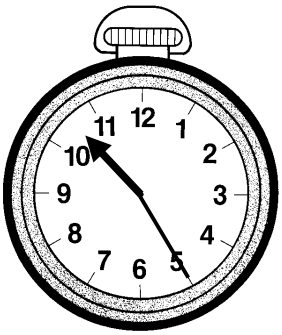

_____ _____ _____ _____

_____ _____ _____ _____

Zeit 1

Trage die entsprechenden Uhrzeit ein.

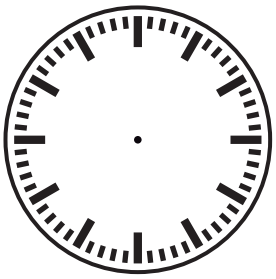

10 Uhr 30 min

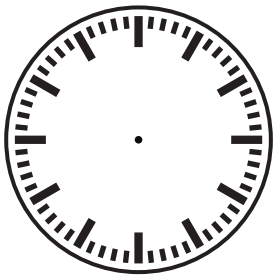

0 Uhr 45 min

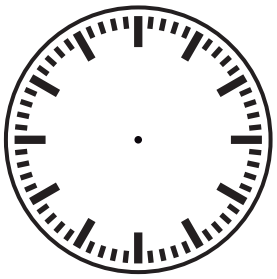

16 Uhr 35 min

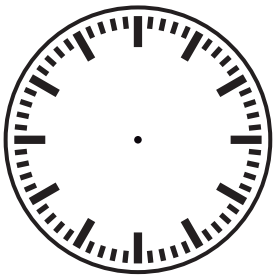

21 Uhr 0 min

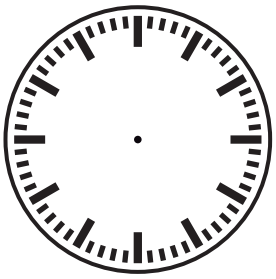

4 Uhr 5 min

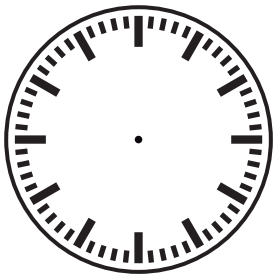

5 Uhr 20 min

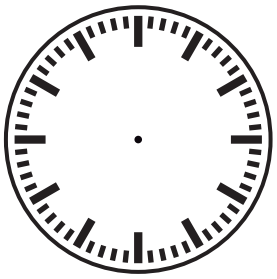

6 Uhr 10 min

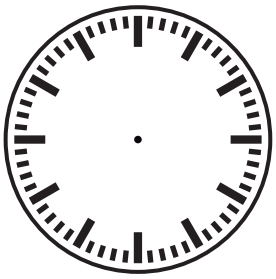

19 Uhr 10 min

Uhrzeit

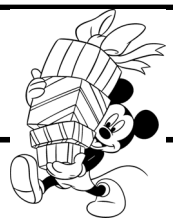

Wie spät ist es?

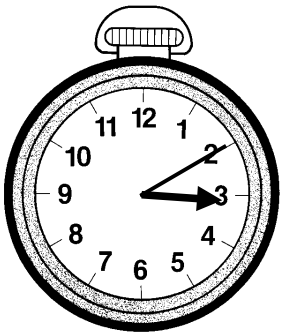

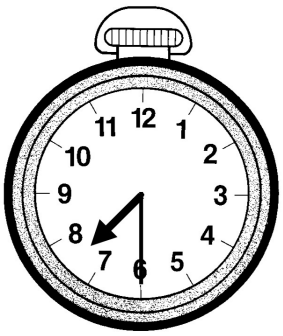

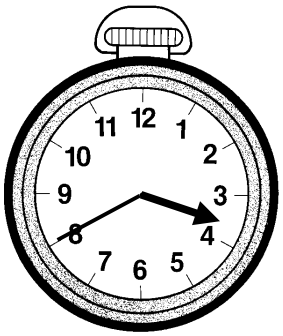

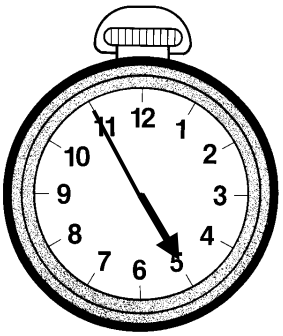

____ Uhr ____ min _____ _____ _____

____ Uhr ____ min _____ _____ _____

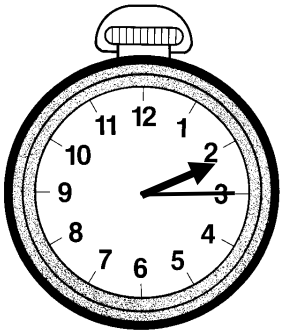

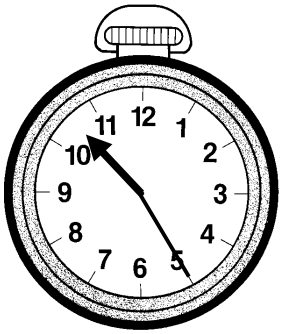

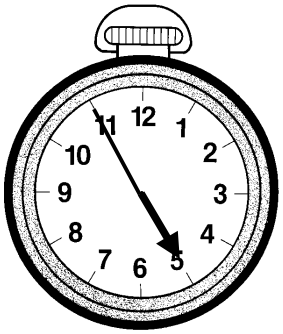

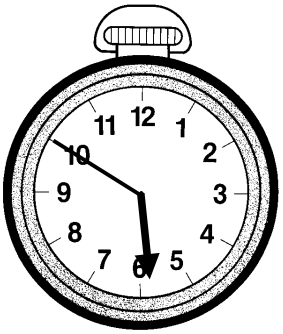

_____ _____ _____ _____

_____ _____ _____ _____

Zeit 2

Trage die entsprechenden Uhrzeit ein.

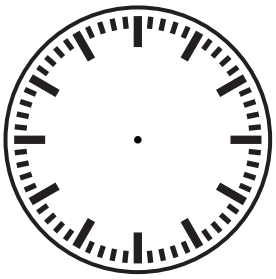

3 Uhr 45 min

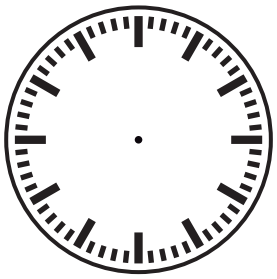

21 Uhr 50 min

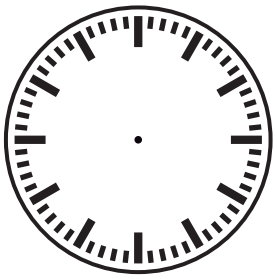

12 Uhr 45 min

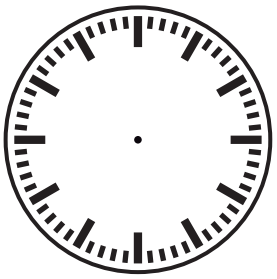

21 Uhr 5 min

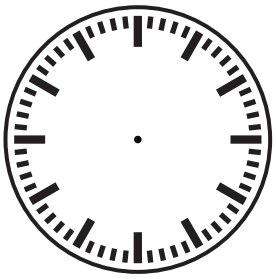

17 Uhr 50 min

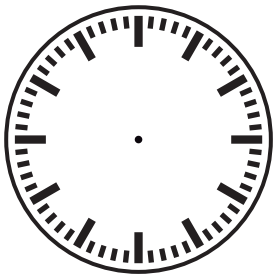

1 Uhr 30 min

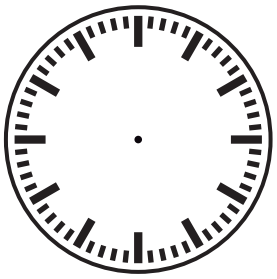

5 Uhr 55 min

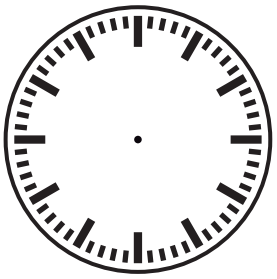

0 Uhr 20 min

Uhrzeit

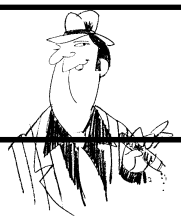

Wie spät ist es?

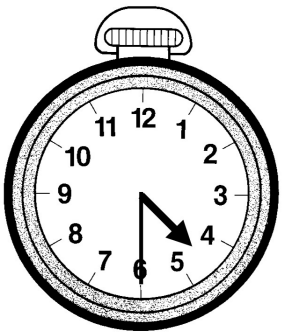

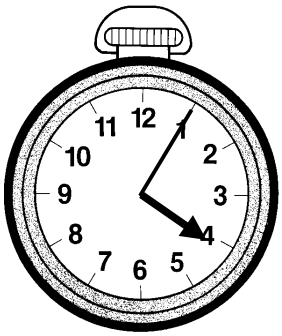

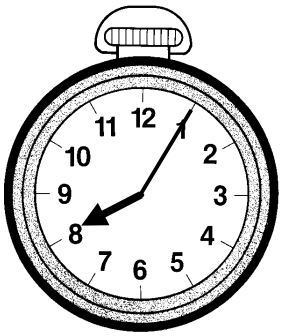

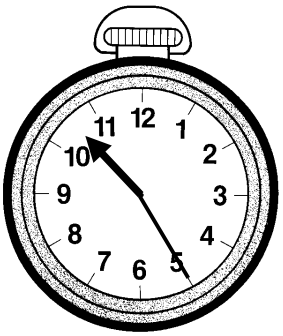

____ Uhr ____ min _____ _____ _____

____ Uhr ____ min _____ _____ _____

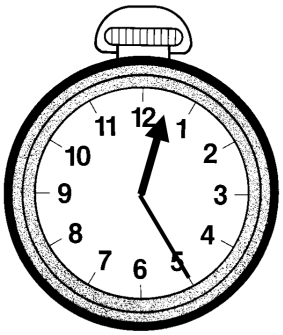

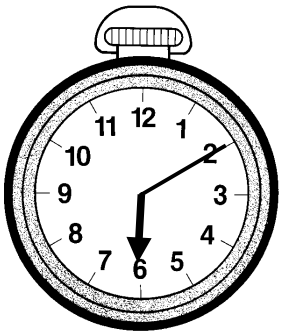

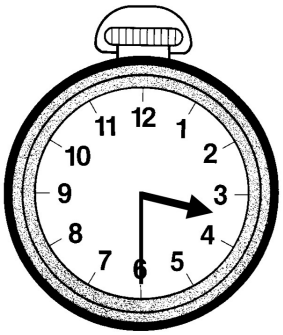

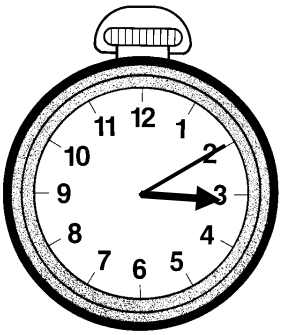

_____ _____ _____ _____

_____ _____ _____ _____

Zeit 3

Trage die entsprechenden Uhrzeit ein.

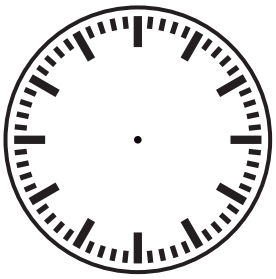

0 Uhr 50 min

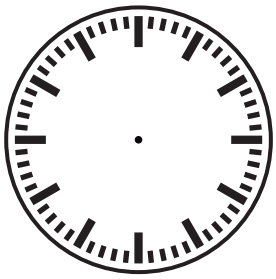

15 Uhr 45 min

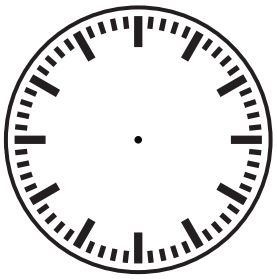

18 Uhr 35 min

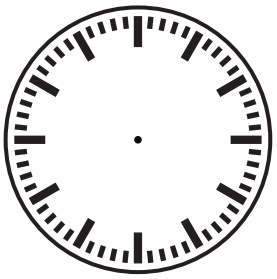

22 Uhr 50 min

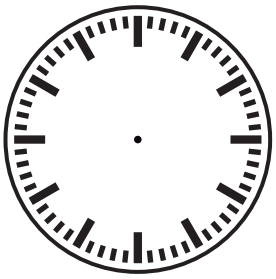

11 Uhr 35 min

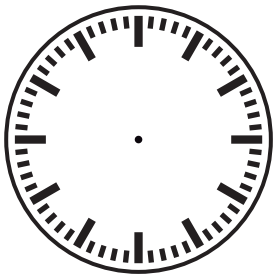

9 Uhr 45 min

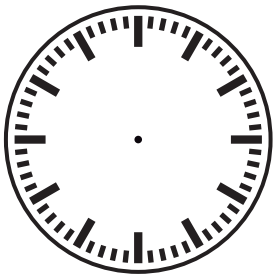

10 Uhr 45 min

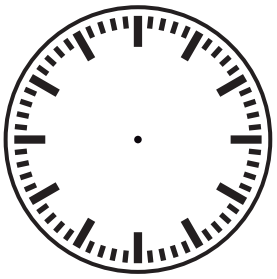

0 Uhr 0 min

Uhrzeit

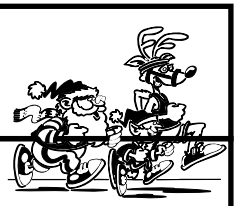

Wie spät ist es?

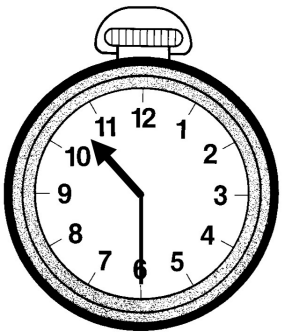

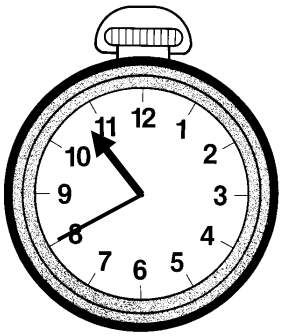

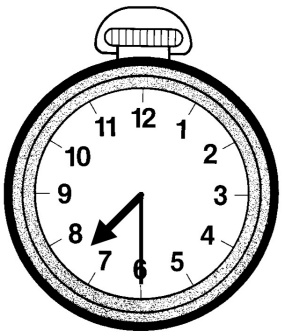

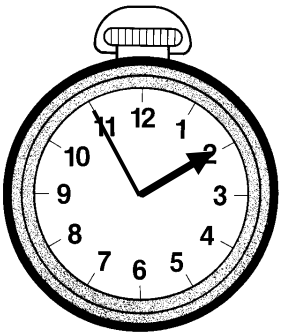

____ Uhr ____ min _____ _____ _____

____ Uhr ____ min _____ _____ _____

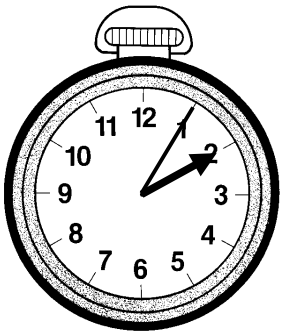

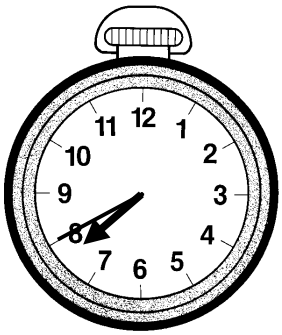

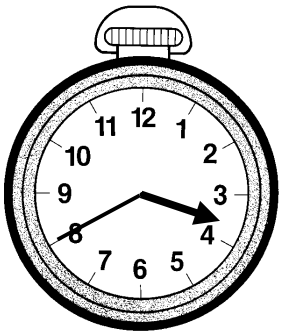

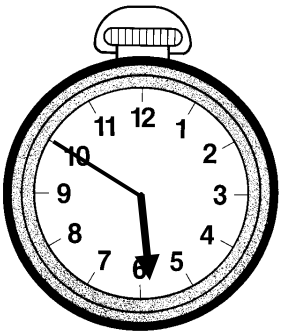

_____ _____ _____ _____

_____ _____ _____ _____

Trage die entsprechenden Uhrzeit ein.

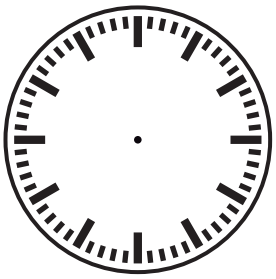

17 Uhr 50 min

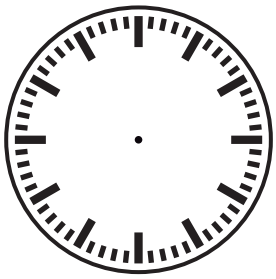

9 Uhr 55 min

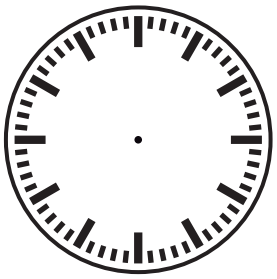

21 Uhr 45 min

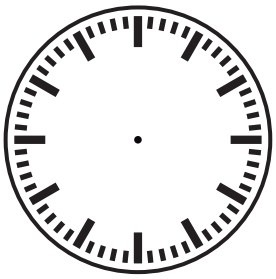

14 Uhr 0 min

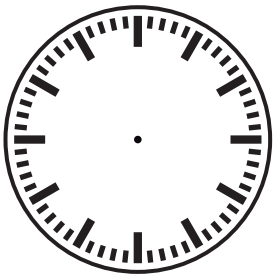

14 Uhr 10 min

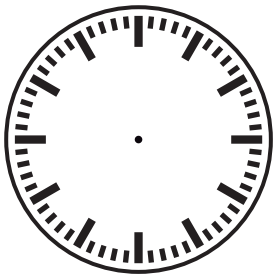

14 Uhr 10 min

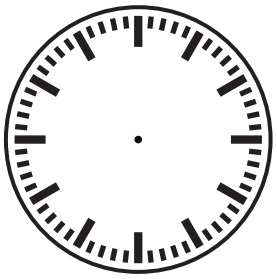

23 Uhr 35 min

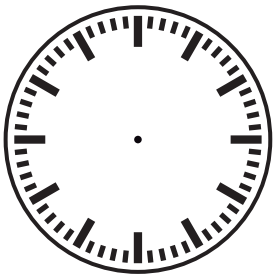

18 Uhr 15 min

Uhrzeit

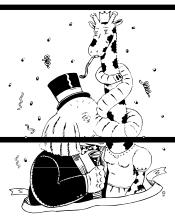

Wie spät ist es?

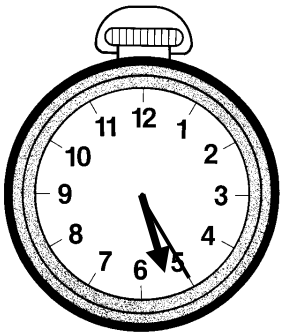
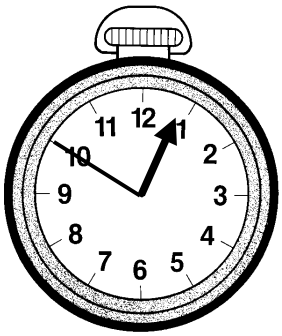
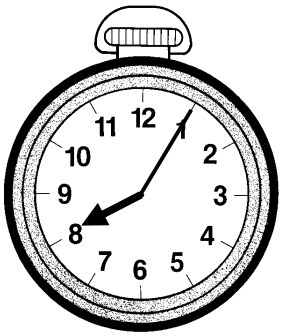
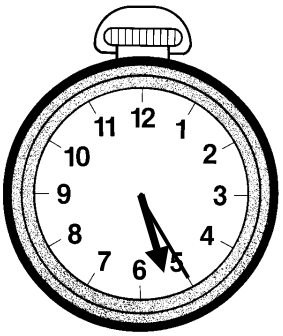

____ Uhr ____ min _____ _____ _____

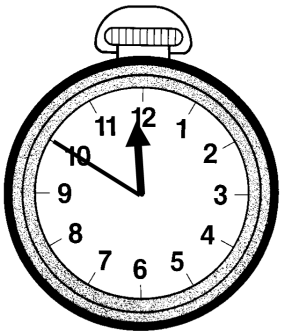

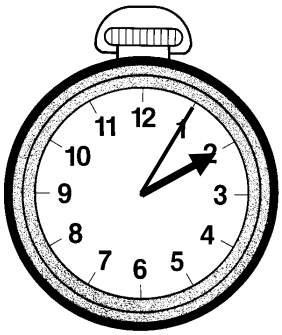

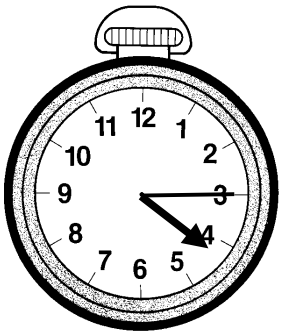

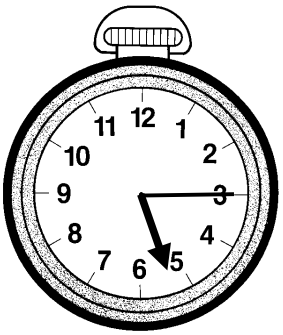

____ Uhr ____ min _____ _____ _____

_____ _____ _____ _____

_____ _____ _____ _____

Trage die entsprechenden Uhrzeit ein.

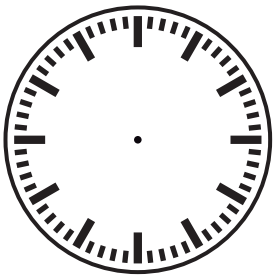

15 Uhr 10 min

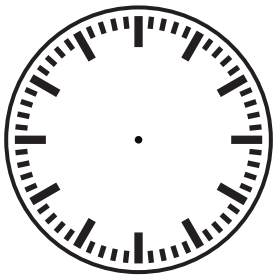

1 Uhr 45 min

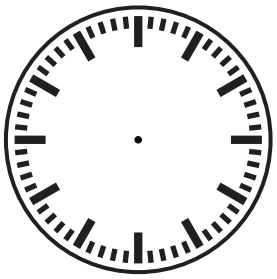

0 Uhr 15 min

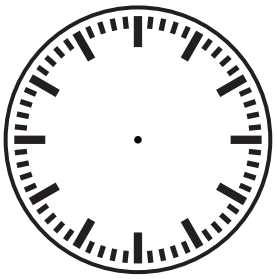

18 Uhr 20 min

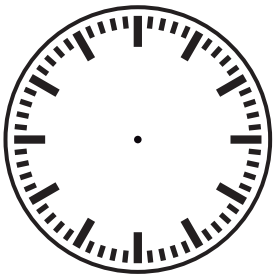

6 Uhr 15 min

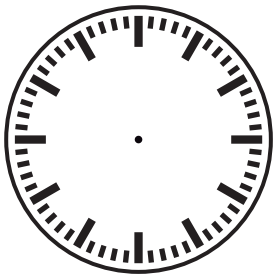

16 Uhr 55 min

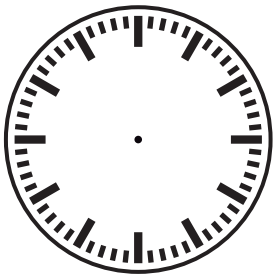

10 Uhr 35 min

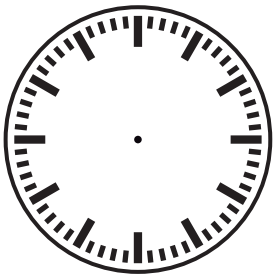

22 Uhr 55 min